# COUNTING & ADDITION

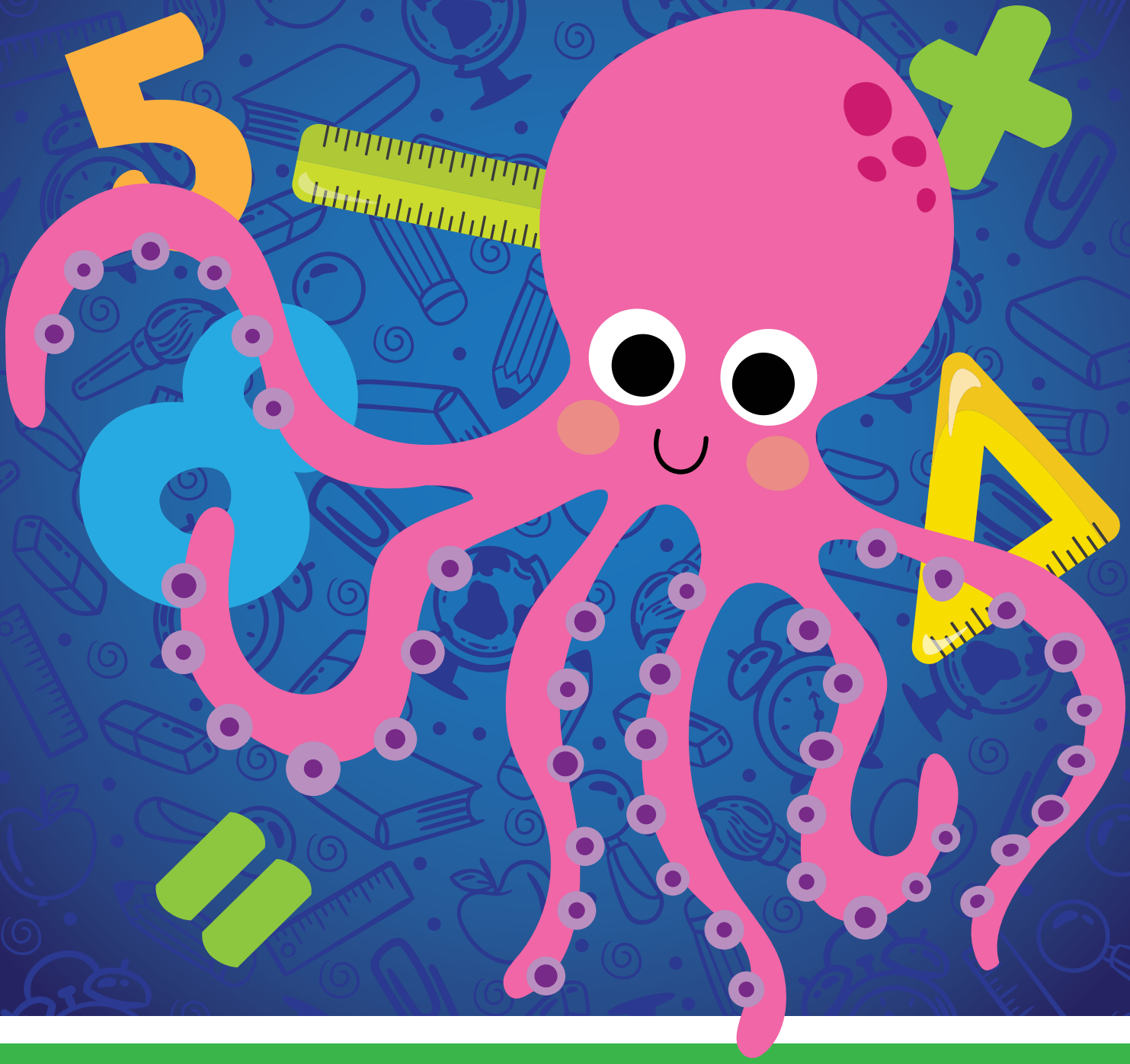

## WORKBOOK FOR 4-6 YEAR OLDS

1



Name

Date

# Counting Worksheet

**Circle the right answer**

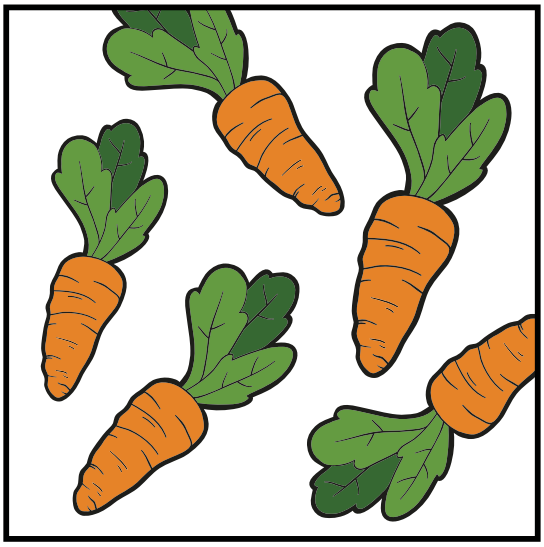

5 6 7

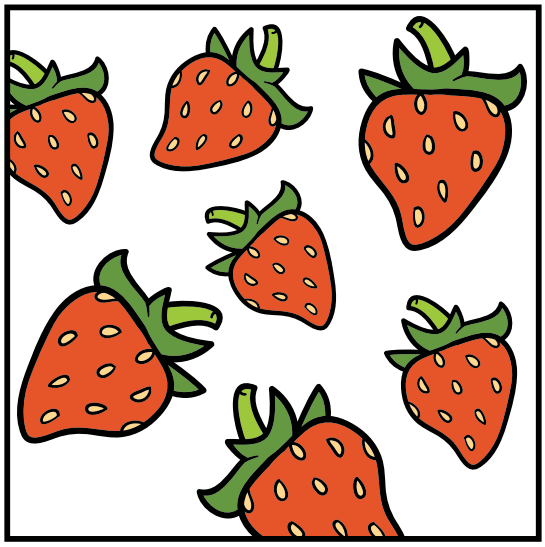

6 7 8

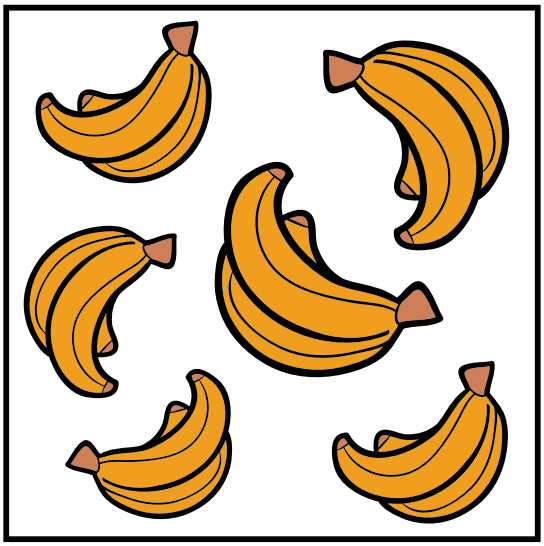

5 6 7

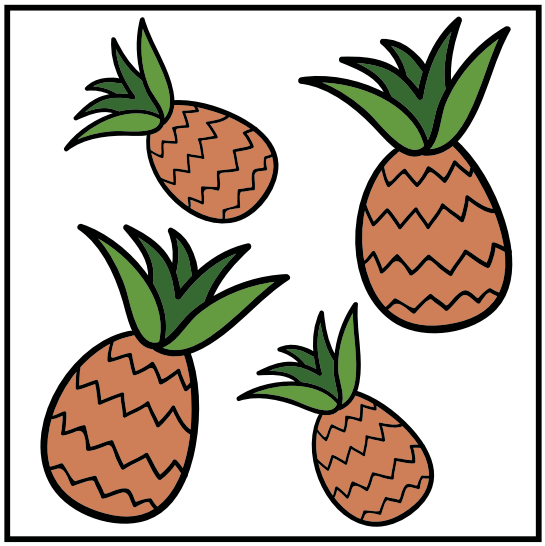

5 4 3

2



Name

Date

# Counting Worksheet

**Circle the right answer**

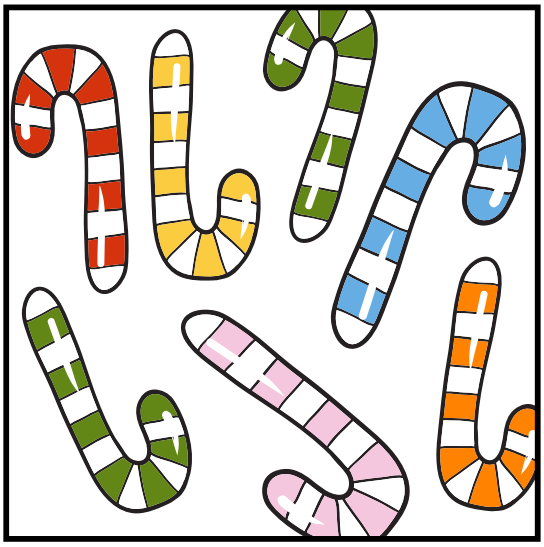

6 7 8

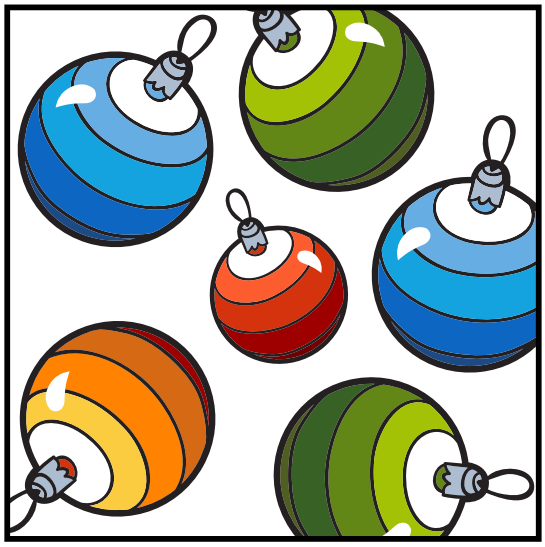

5 7 6

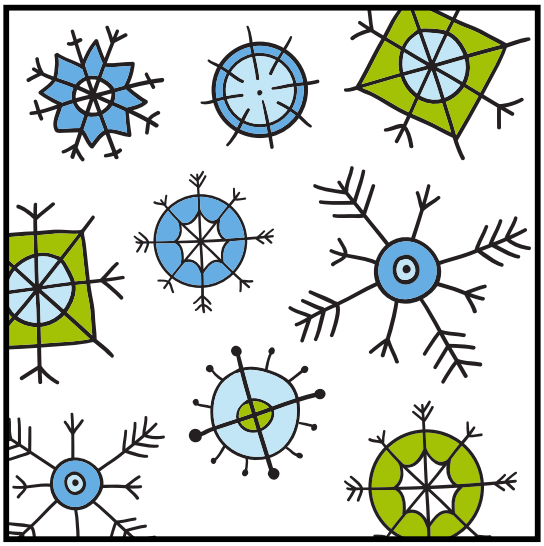

8 9 7

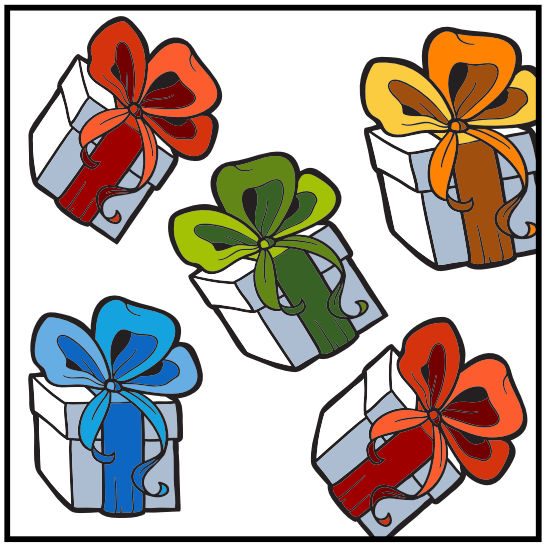

4 6 5

3



Name

Date

# Counting Worksheet

**Circle the right answer**

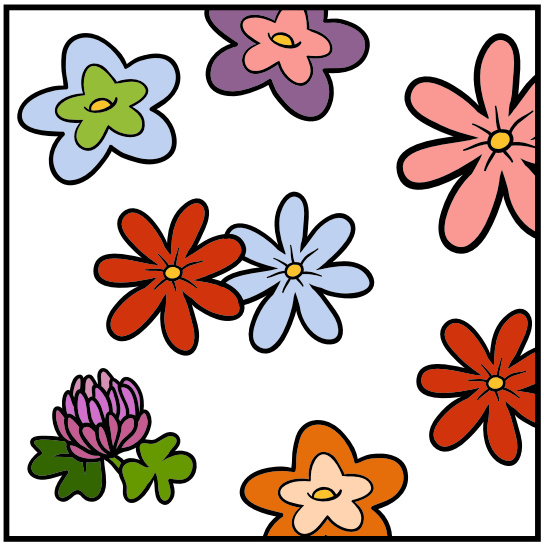

6 9 8

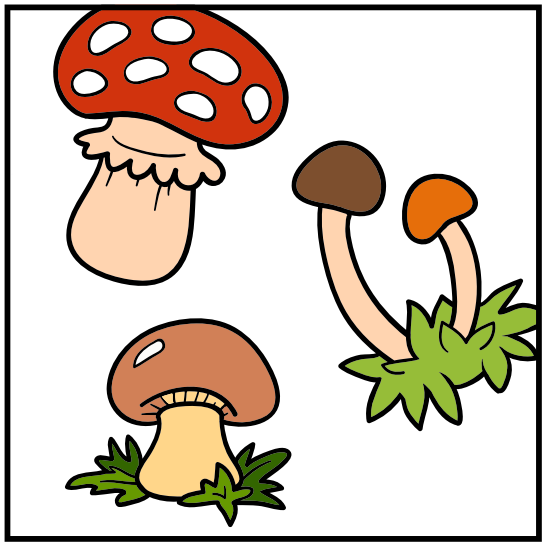

5 4 2

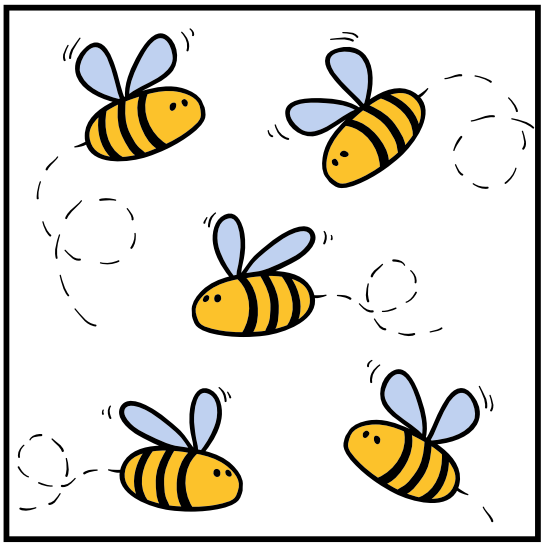

5 6 4

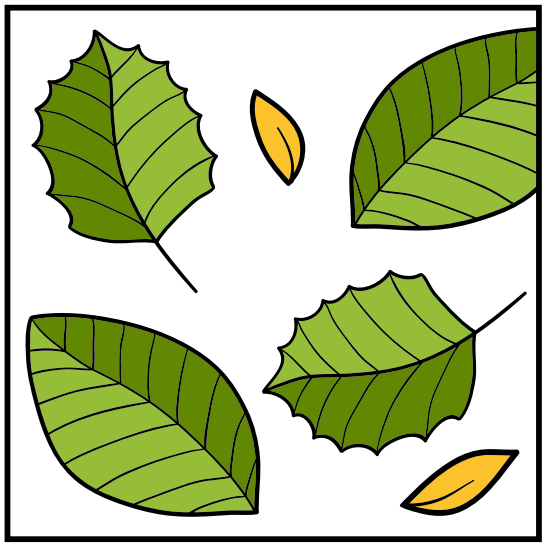

5 6 8

4

Mathematics Worksheets

Name

Date

# Counting Worksheet

**Circle the right answer**

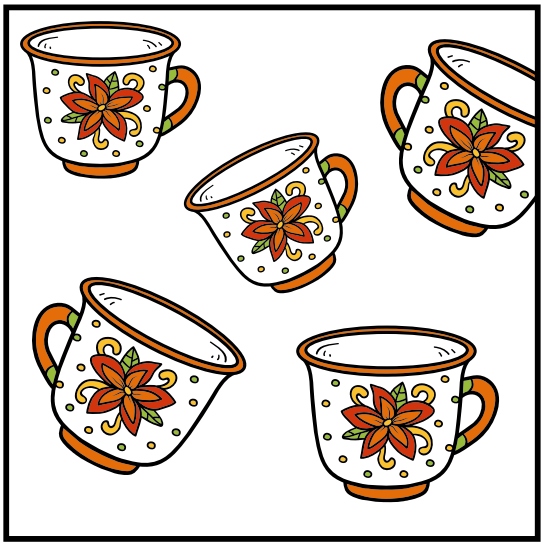

6 5 7

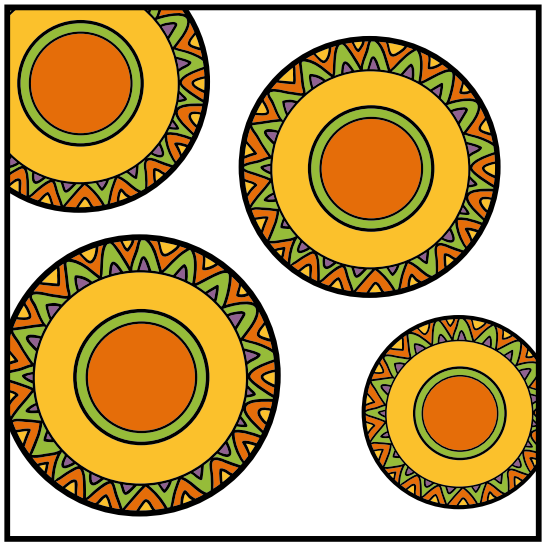

5 4 3

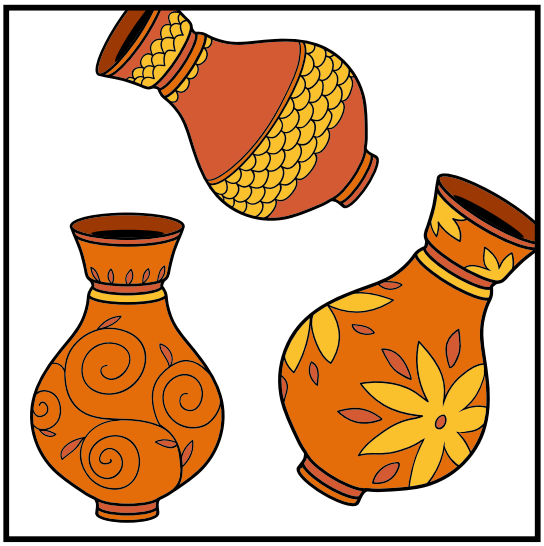

3 4 2

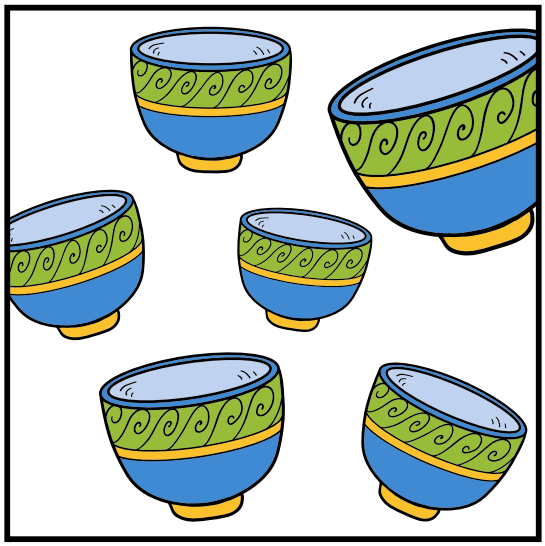

5 6 7

5



Name

Date

# Counting Worksheet

**Circle the right answer**

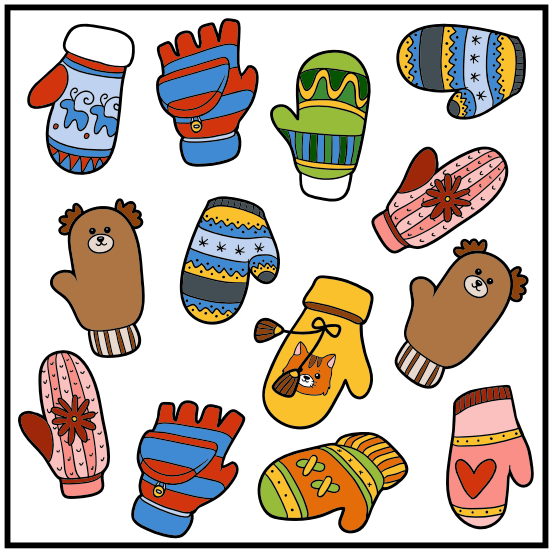

11 13 14

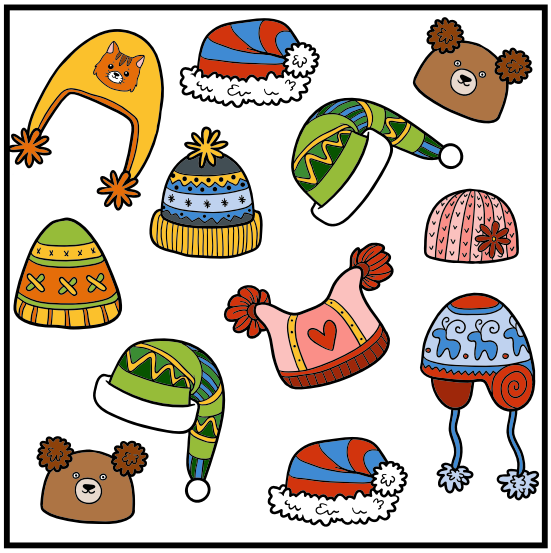

10 12 13

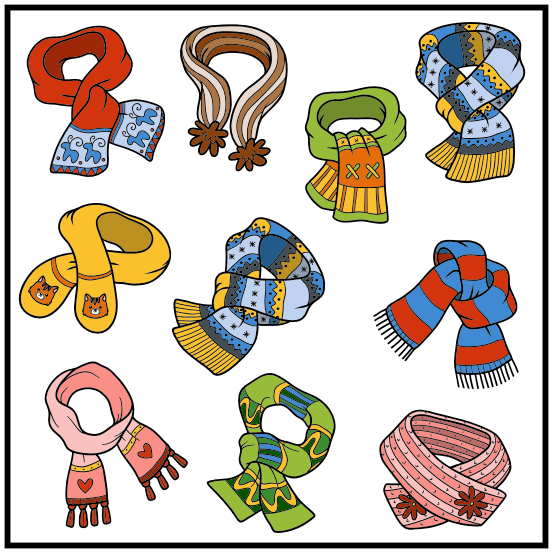

10 11 9

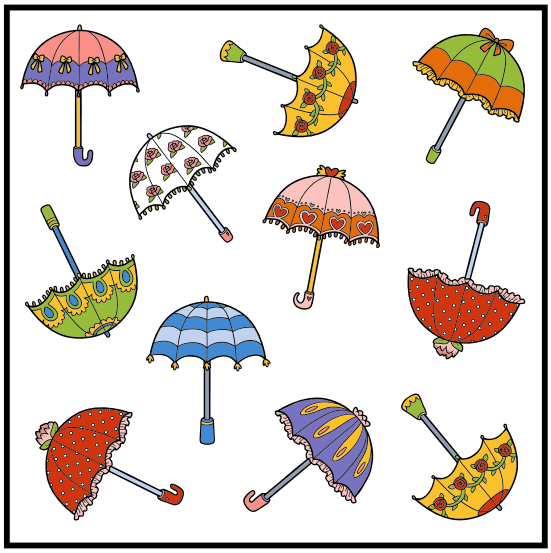

10 11 12

6



Name

Date

# Counting Worksheet

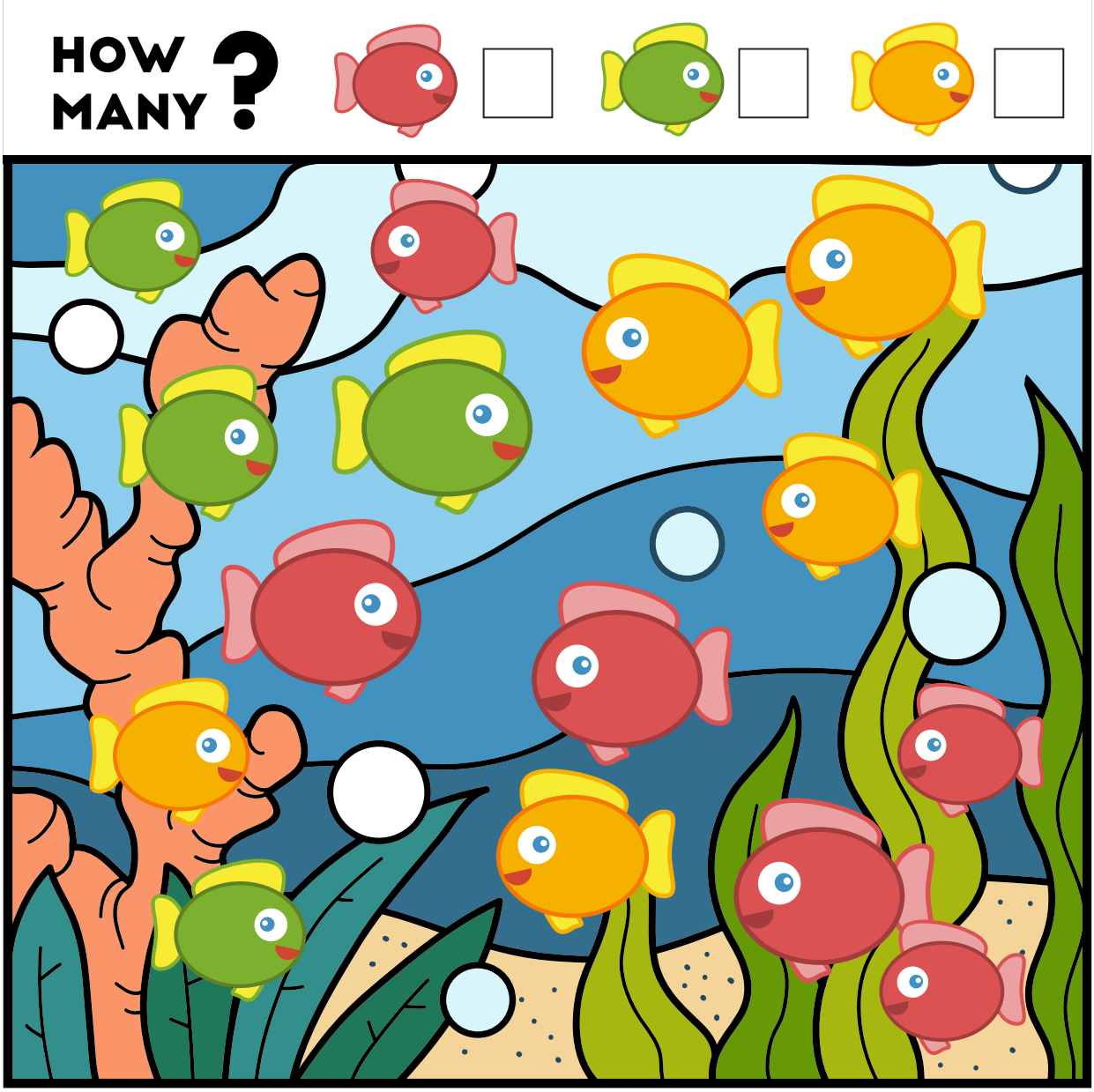

**Count the number of fish**

7



Name

Date

# Counting Worksheet

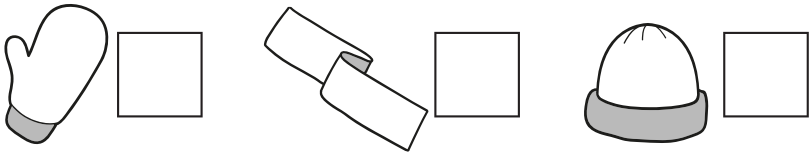

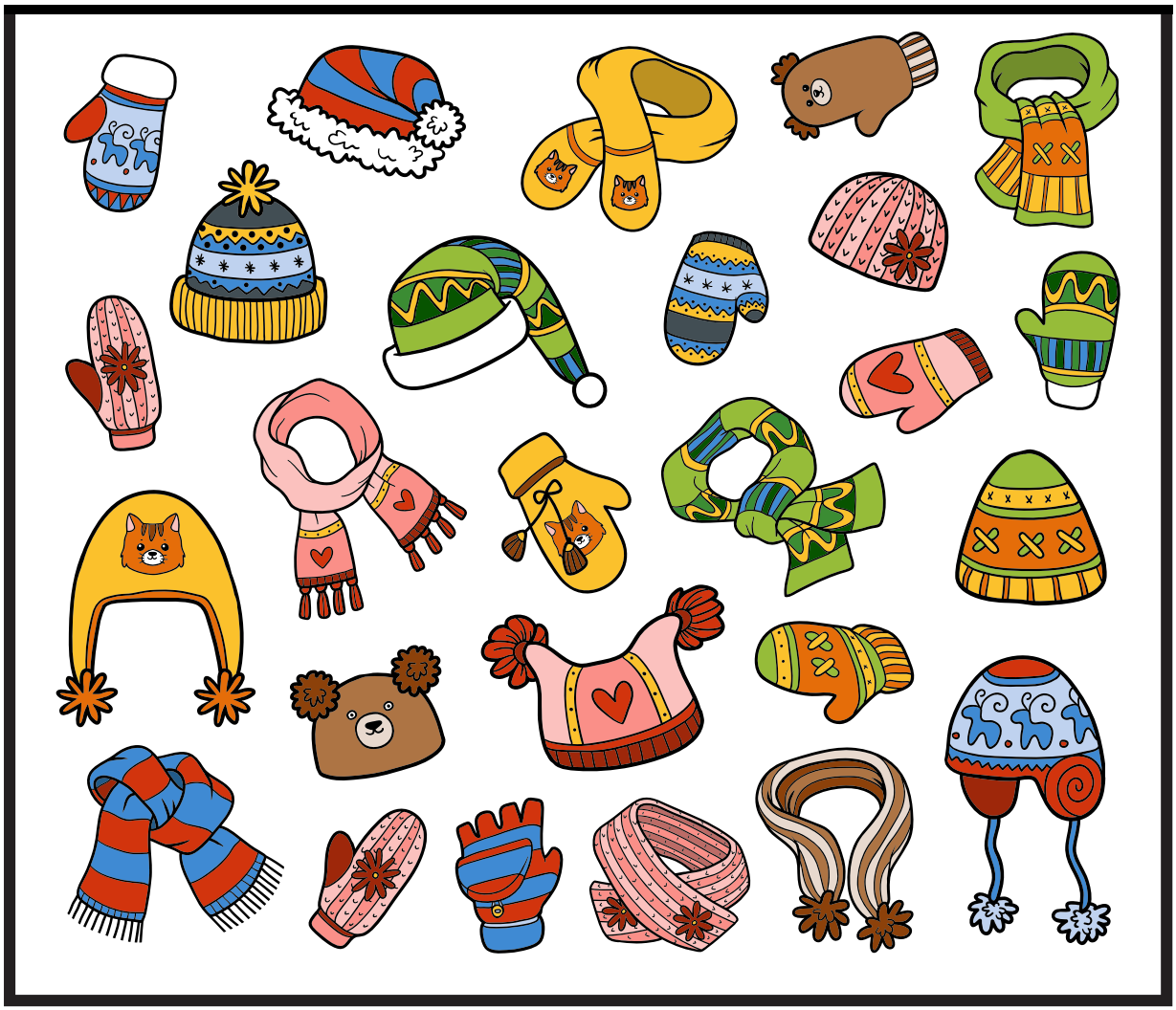

**Count the various winter clothes**

HOW MANY ?

8



Name

Date

# Counting Worksheet

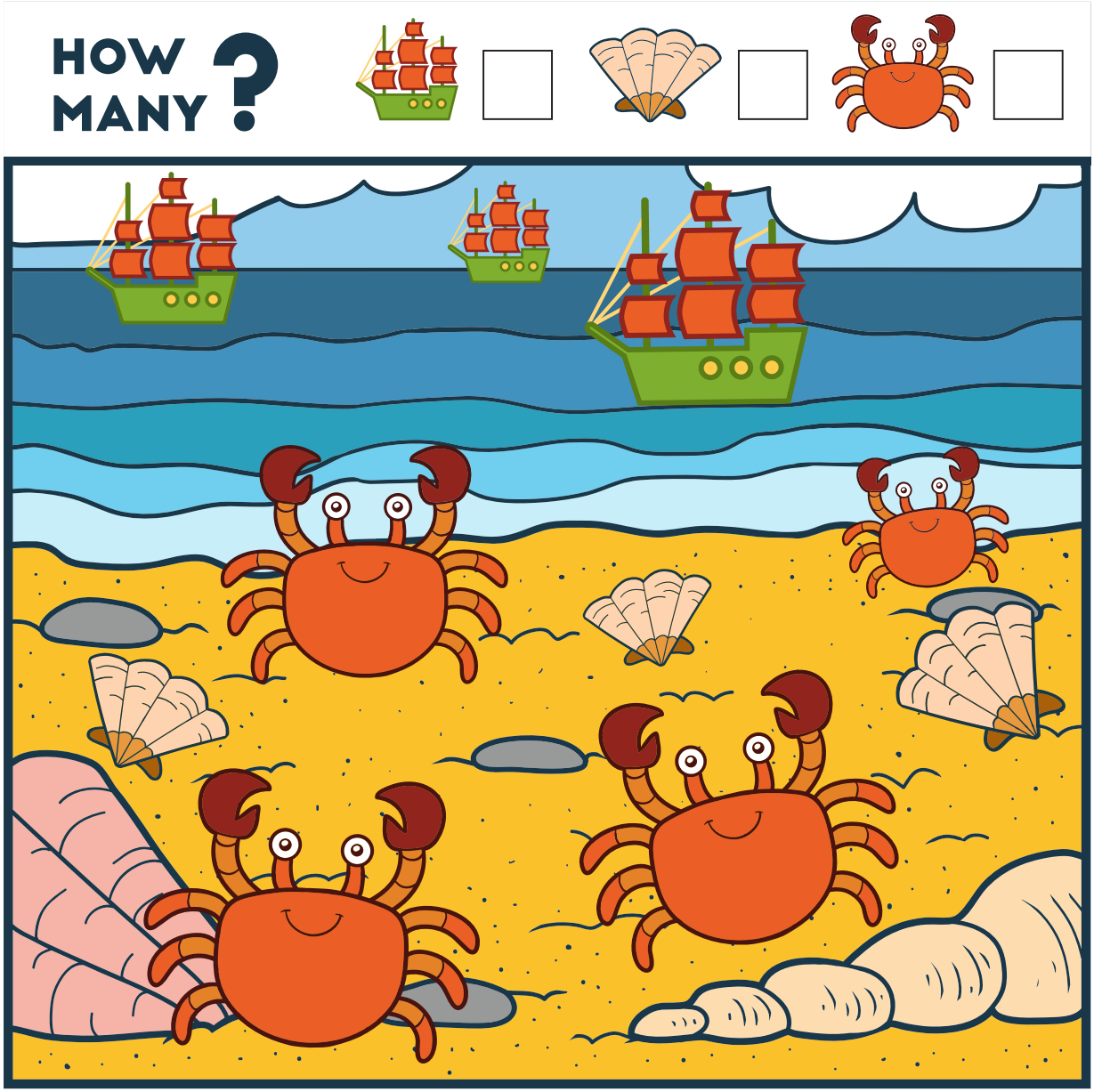

**Count the marked objects**

9



Name

Date

# Counting Worksheet

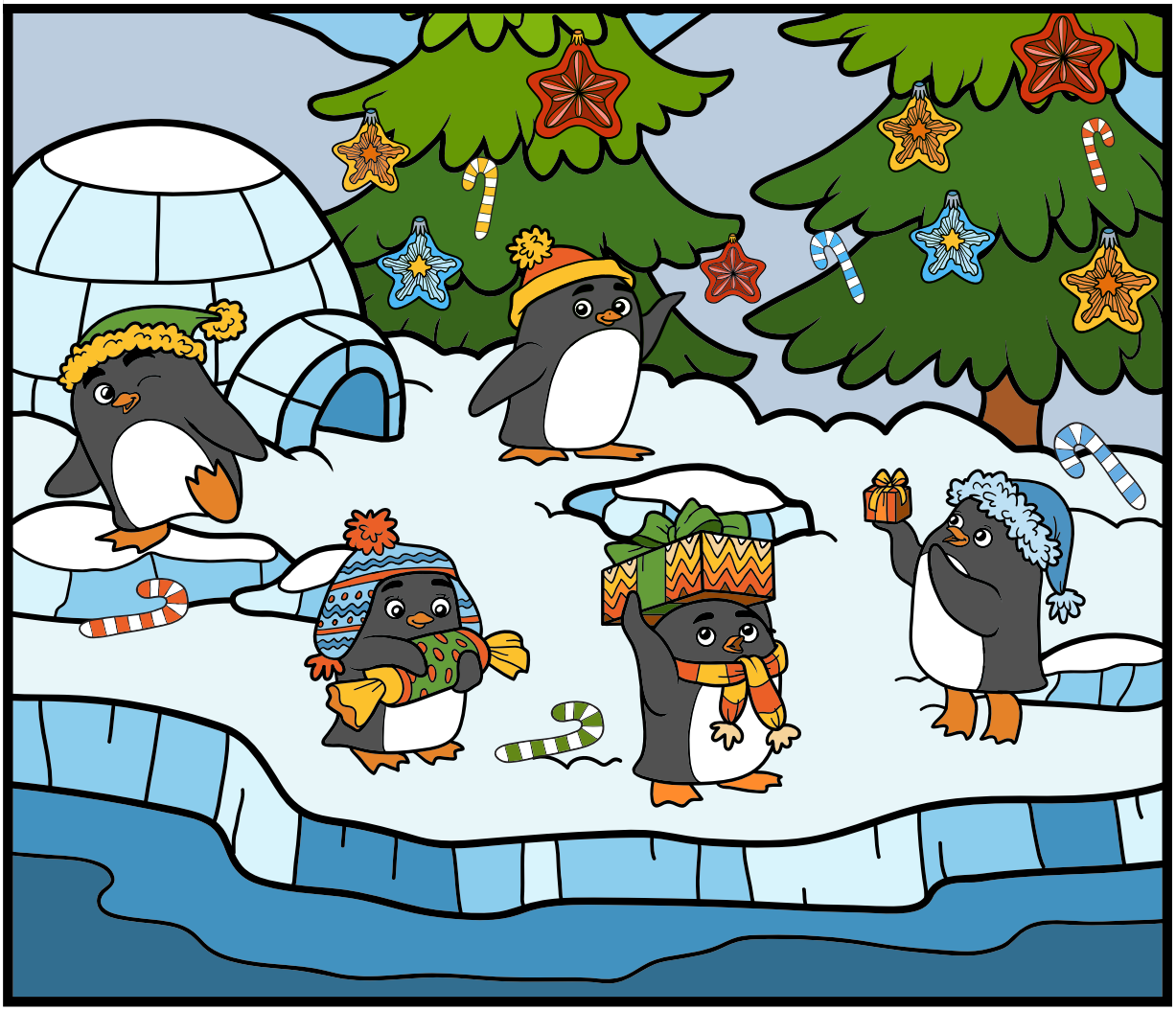

**Count the christmas decorations & penguins**

HOW MANY ?

10



Name

Date

# Counting Worksheet

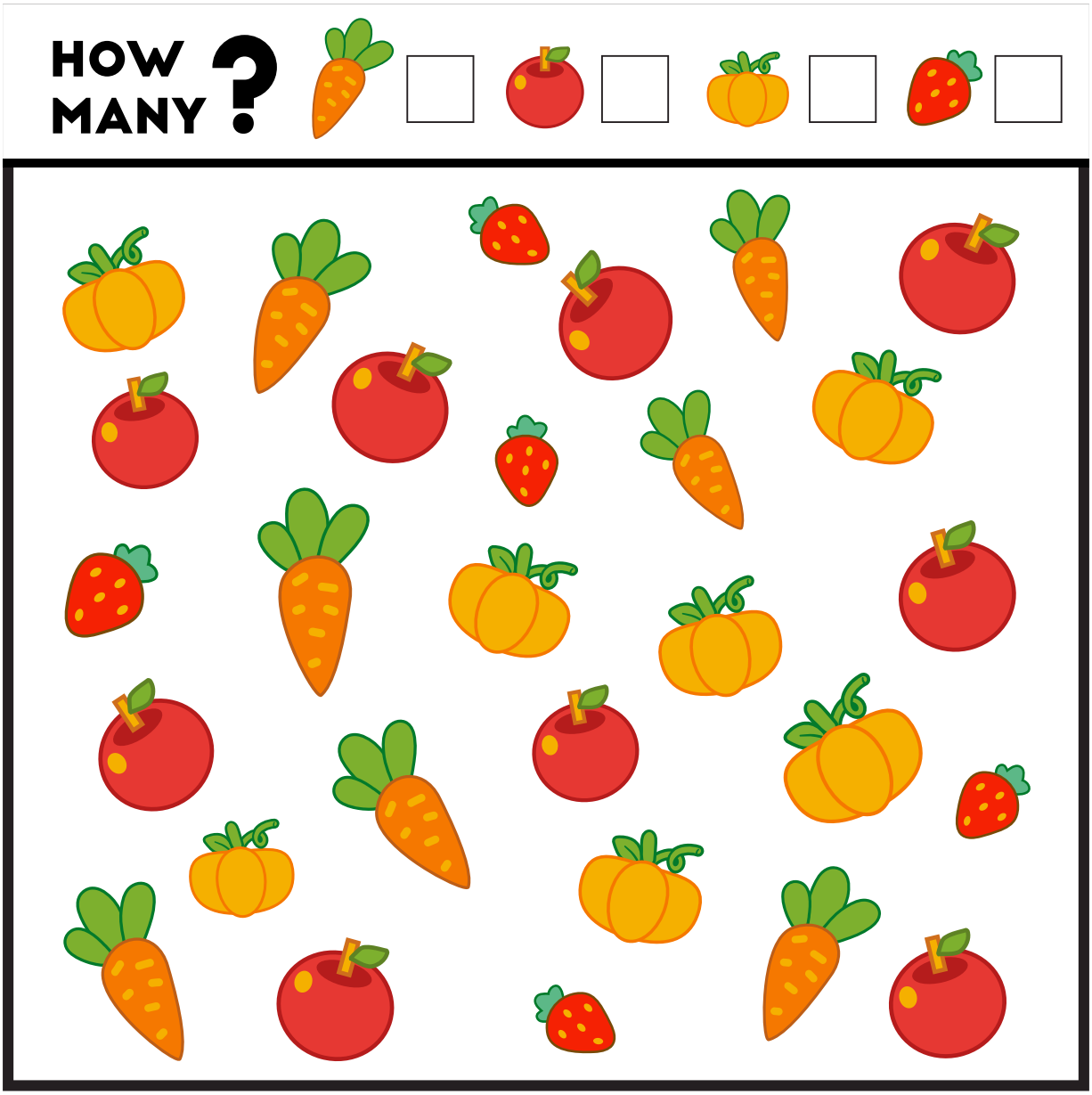

**Count the vegetables**

HOW MANY ?

Name

Date

# Counting Worksheet

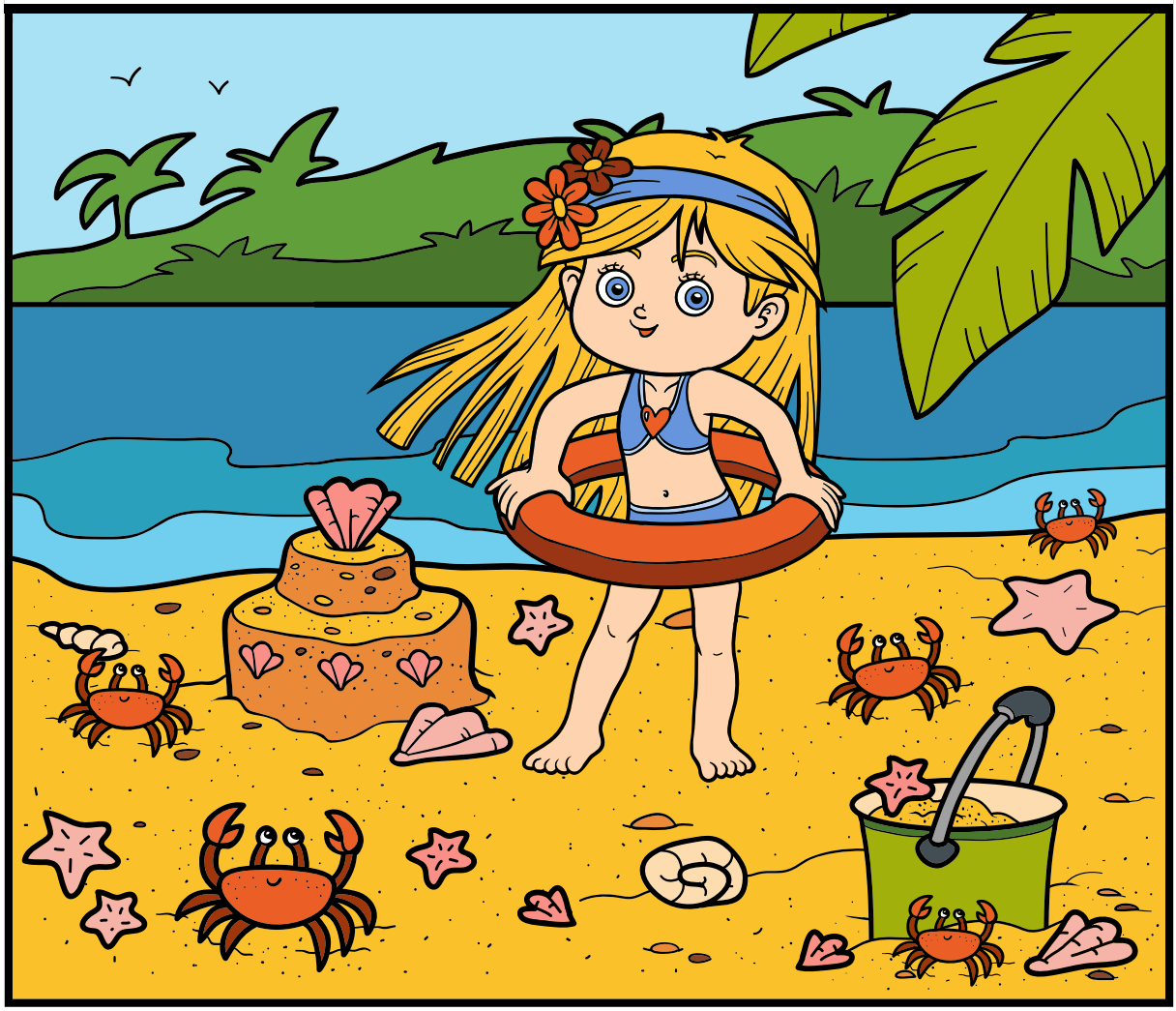

**Circle the objects on the beach**

HOW MANY ?

Name

Date

# Counting Worksheet

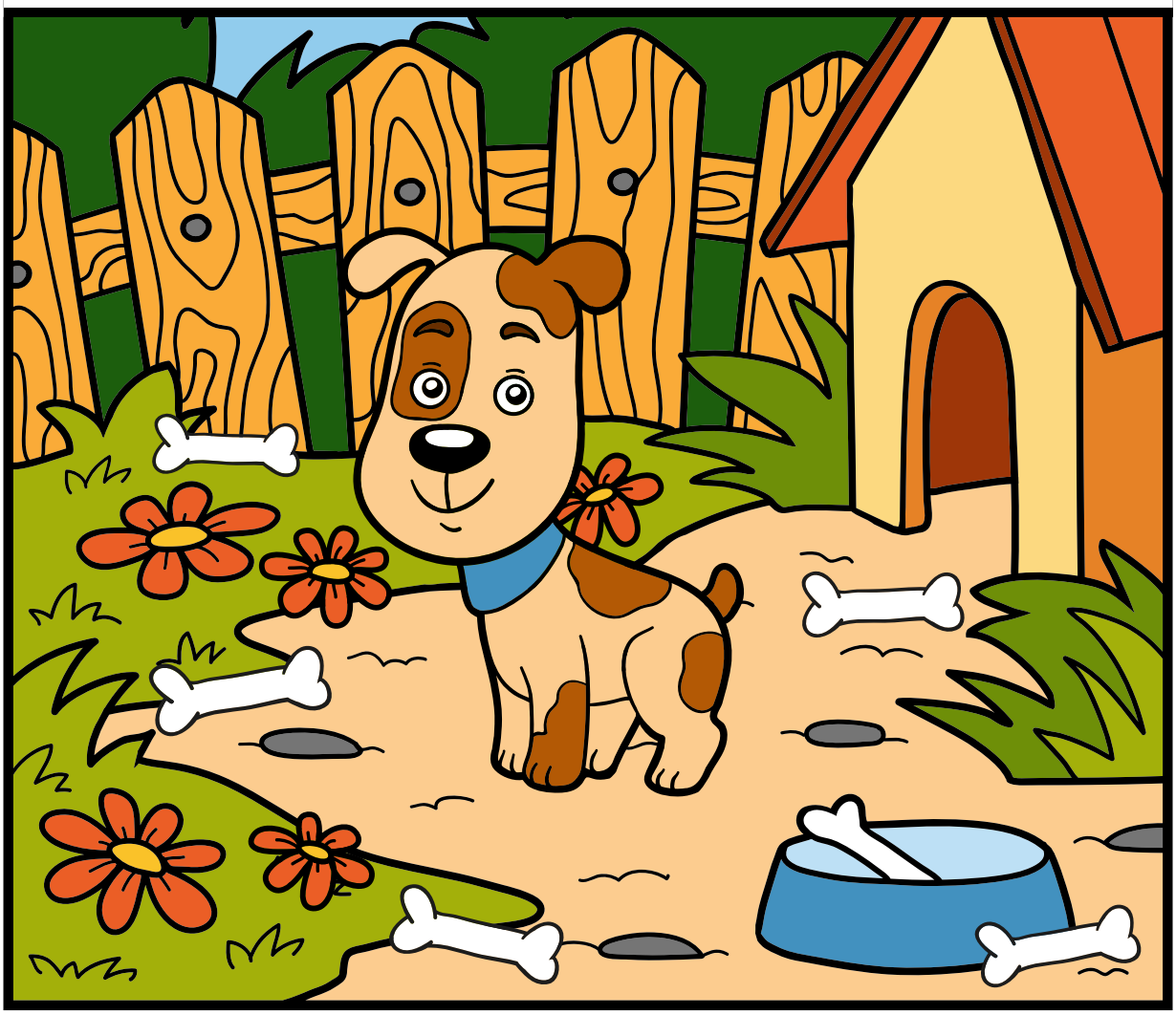

**Count the marked objects**

HOW MANY ?

Name

Date

# Counting Worksheet

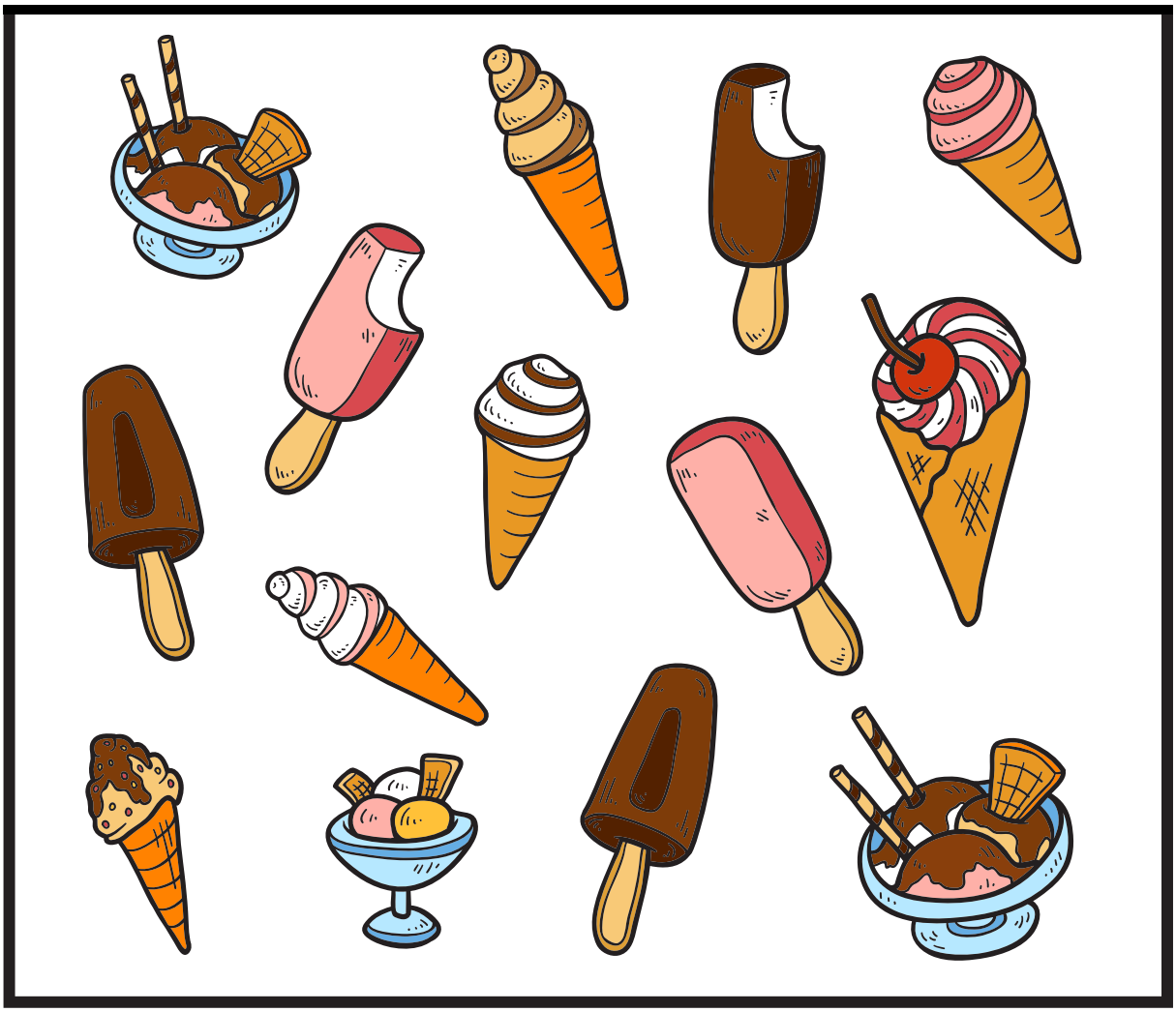

**Circle the ice-creams**

HOW MANY ?

Name

Date

# Counting Worksheet

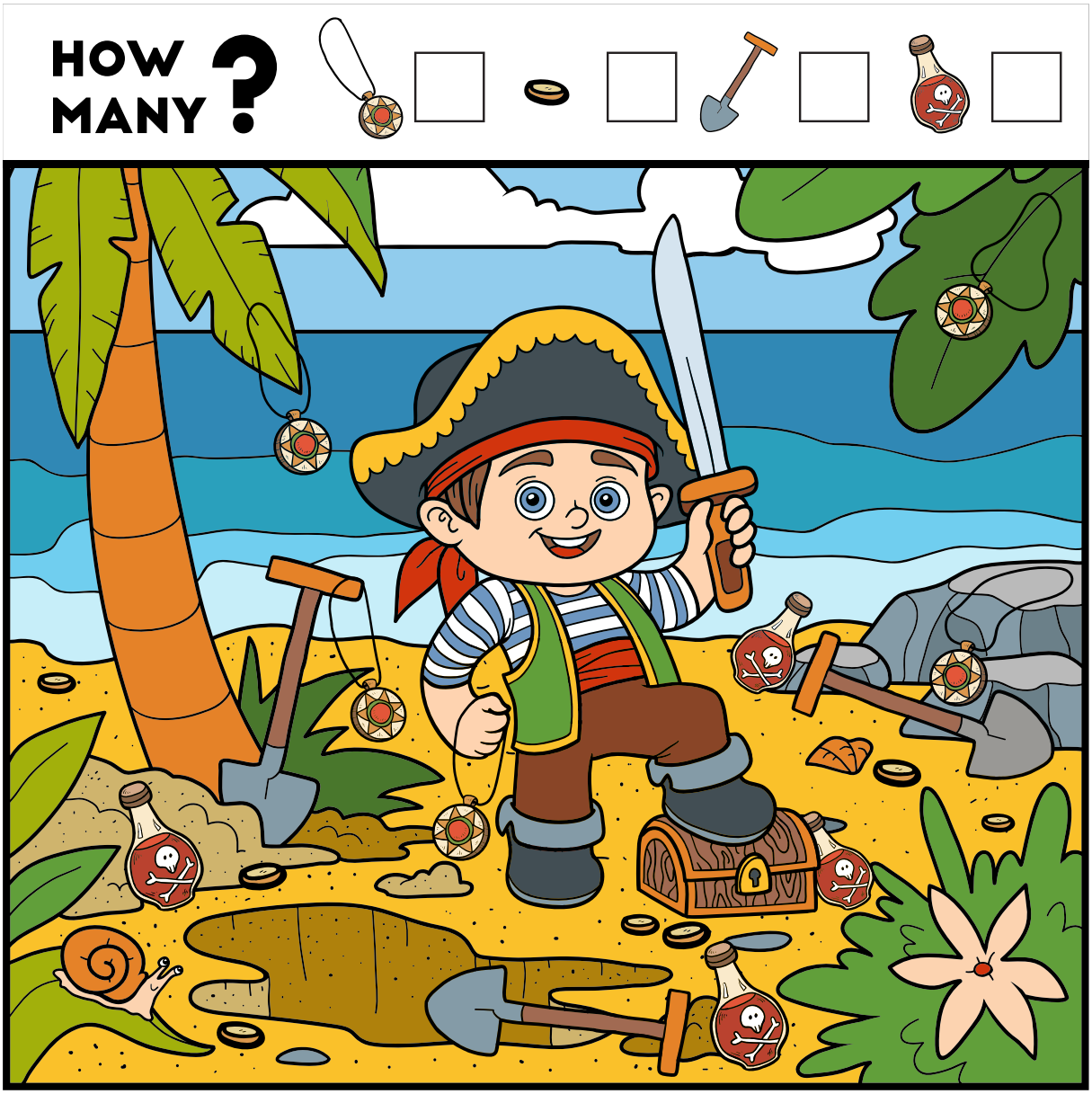

**Count the items in the pirate treasure**

Name

Date

# Counting Worksheet

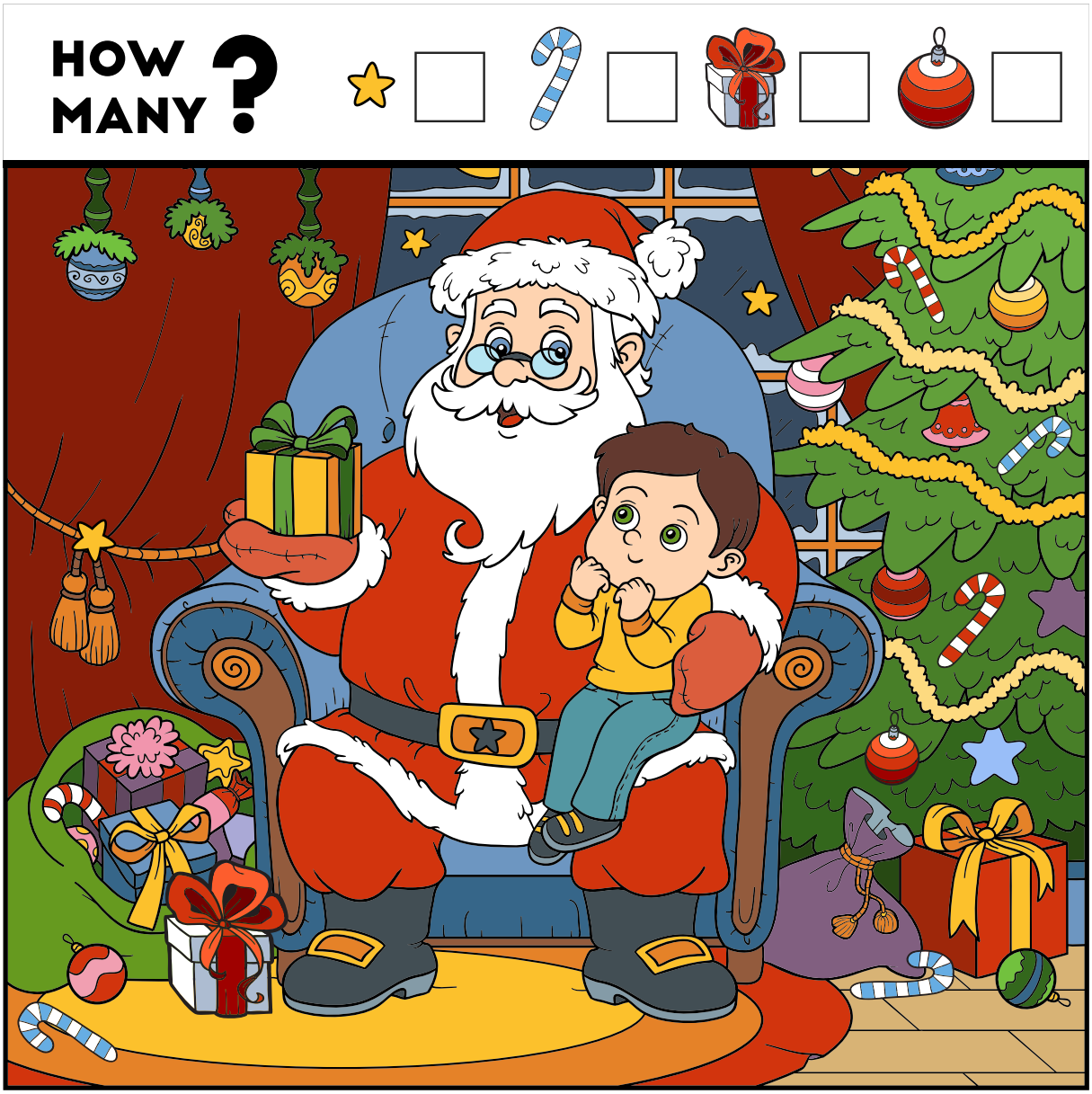

**Circle the various Christmas items**

Name

Date

# Addition Worksheet

**How many animals are on each train?**

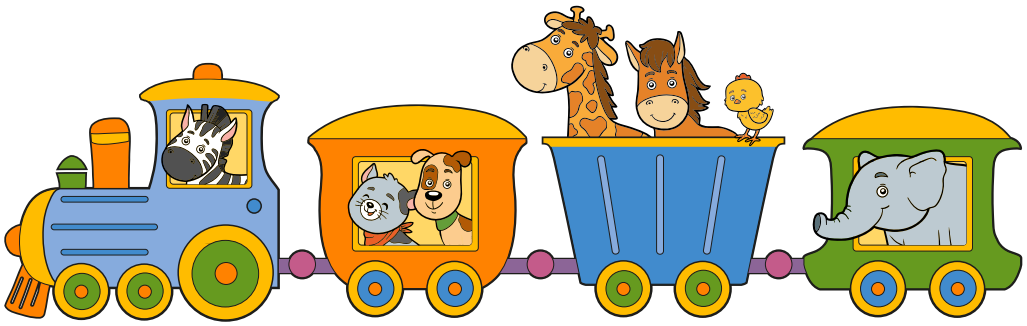

1 + 2 + 3 + 1 = ☐

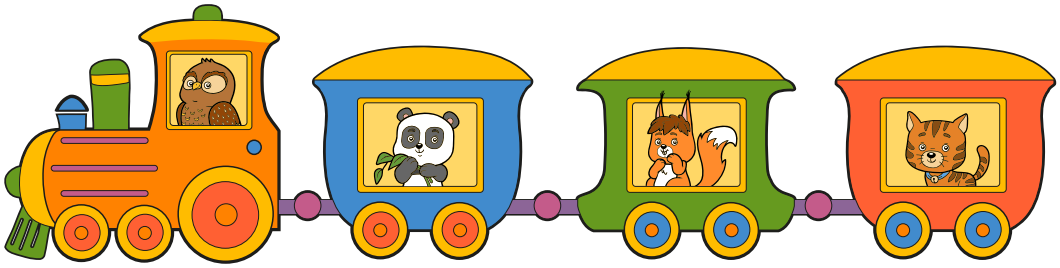

1 + 1 + 1 + 1 = ☐

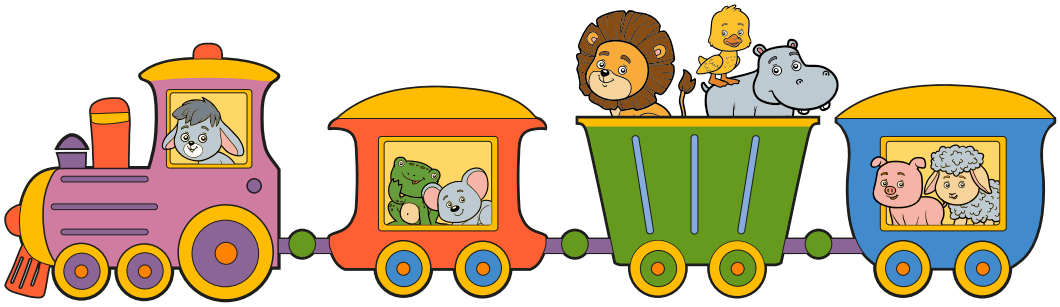

1 + 2 + 3 + 2 = ☐

Name

Date

# Addition Worksheet

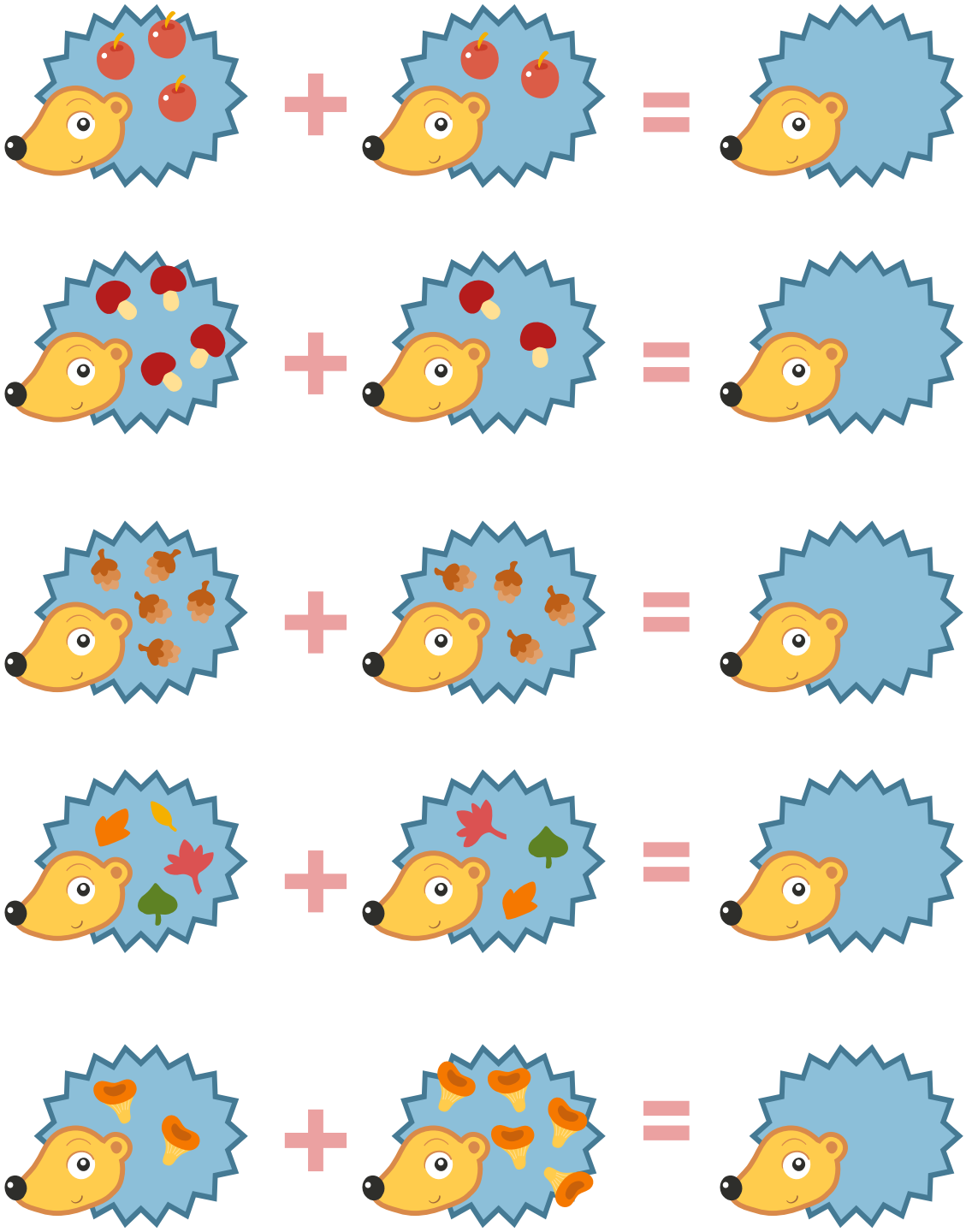

**How many items are stuck on the porcupine?**

Name

Date

# Addition Worksheet

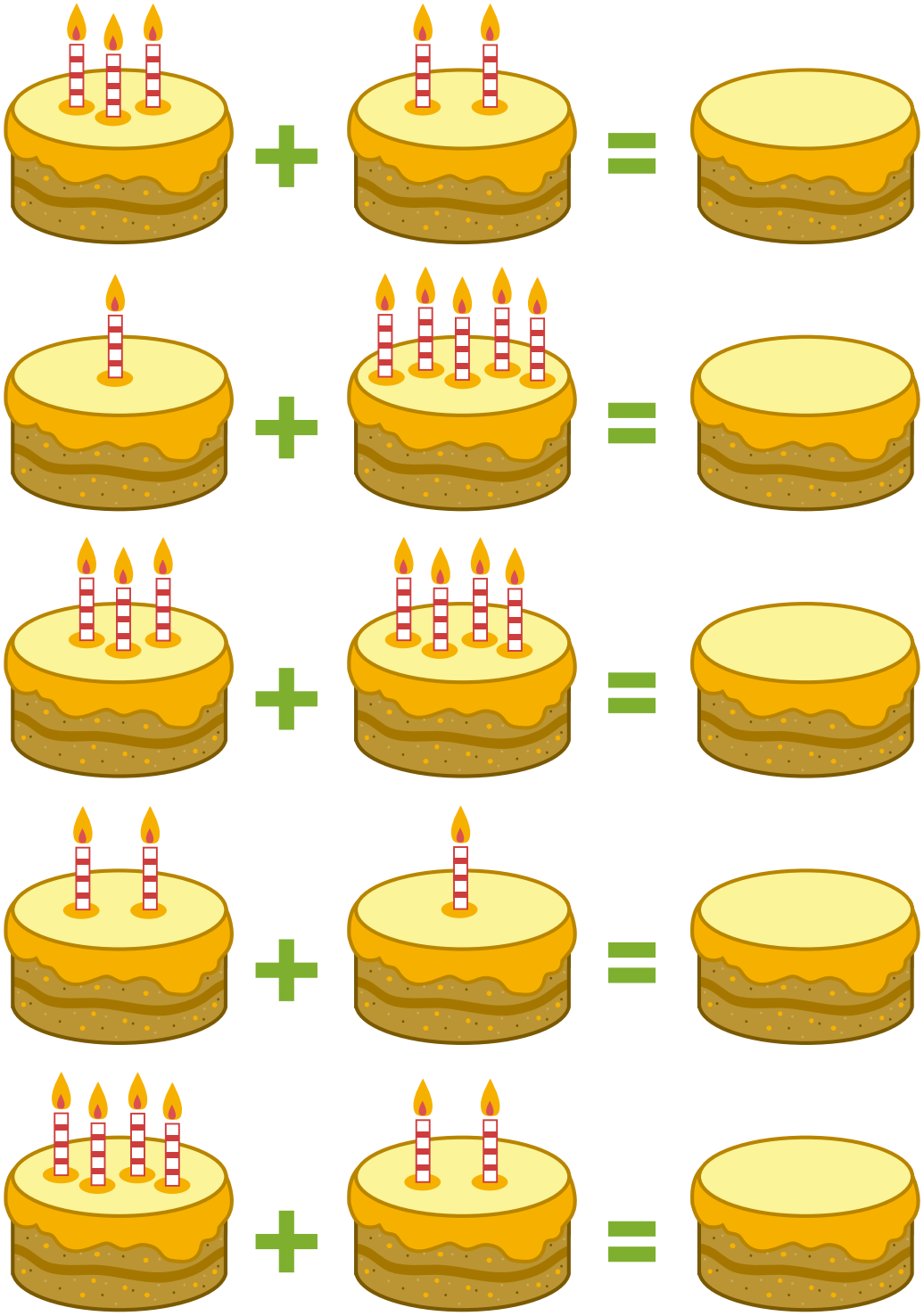

**How many candles are on each cake?**

Name

Date

# Addition Worksheet

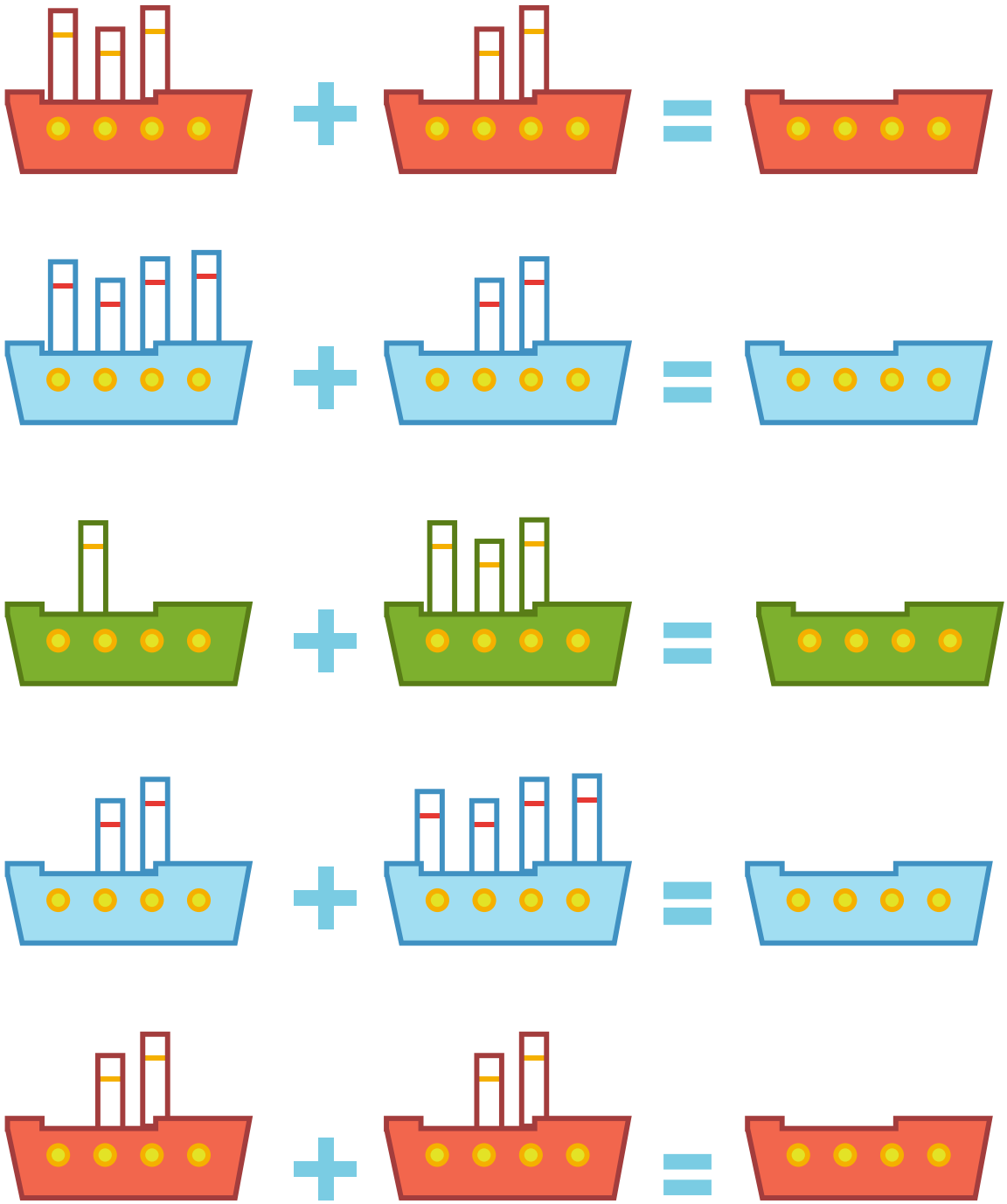

**How many towers are on each ship?**

Name

Date

# Addition Worksheet

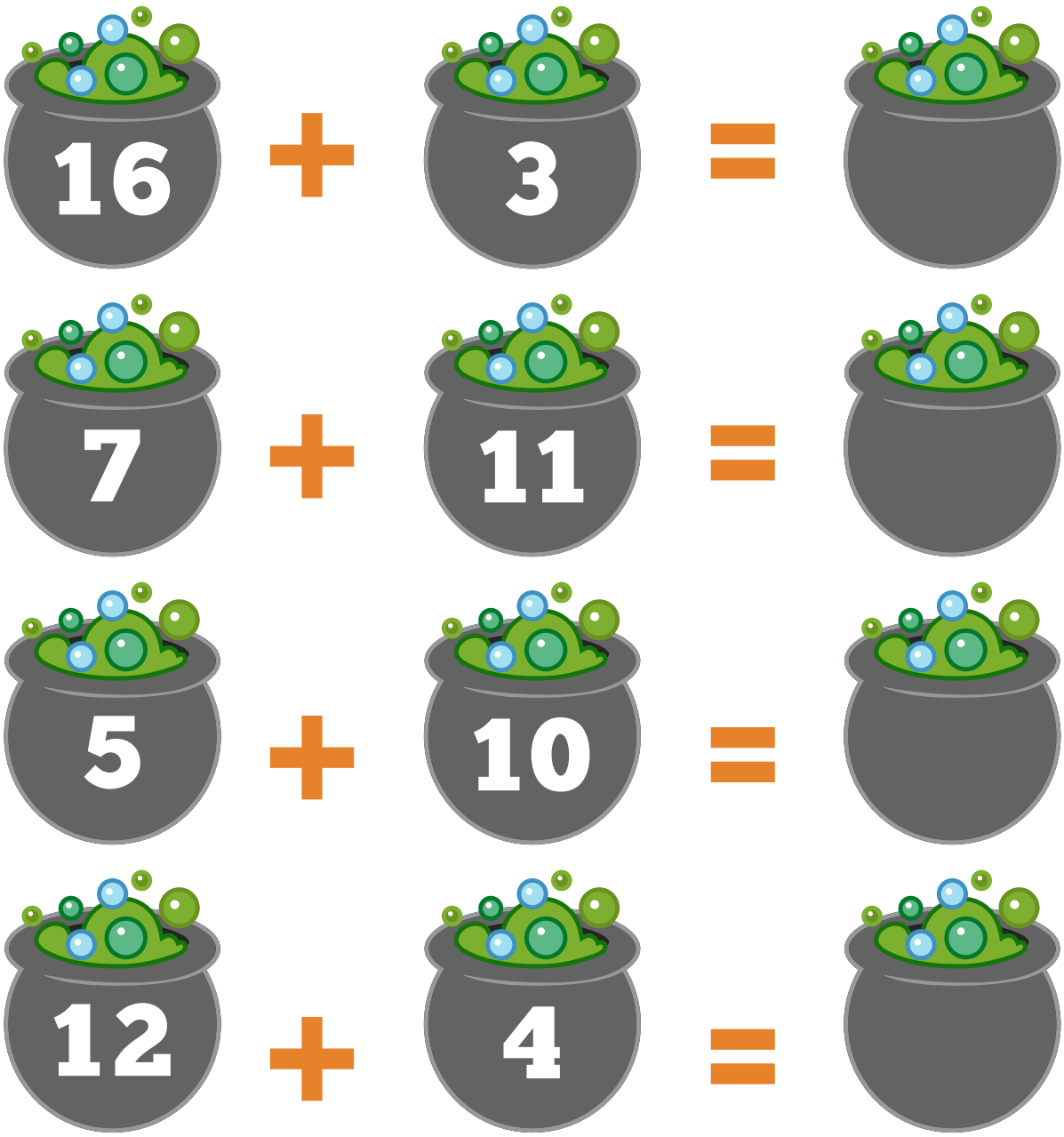

**How many ingredients are on each pot?**

# Answer Keys

**1**

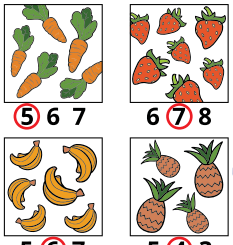


**2**

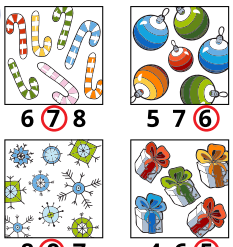


**3**

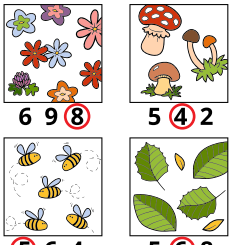


**4**

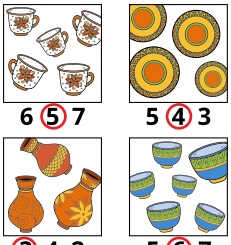


**5**

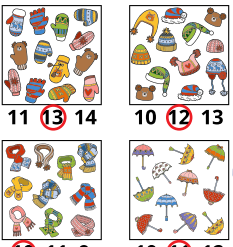


**6**

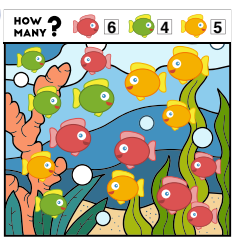


**7**

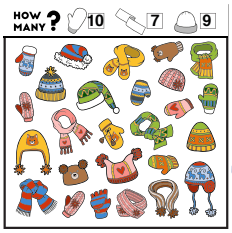


**8**

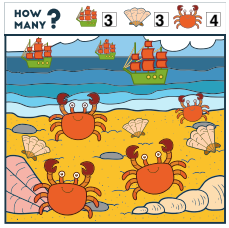


**9**

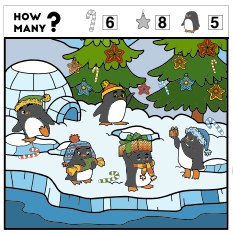


**10**

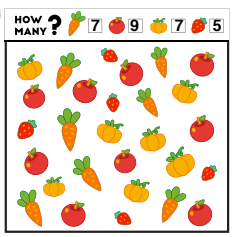


**11**

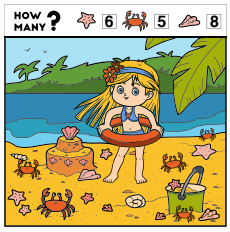


**12**

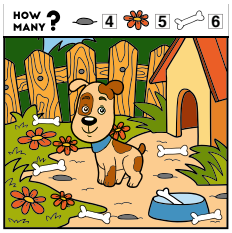


**13**

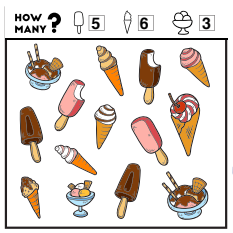


**14**

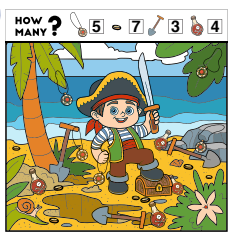


**15**

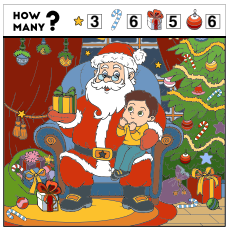


**16**

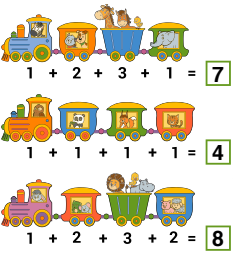


**17**

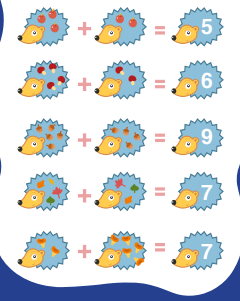


**18**

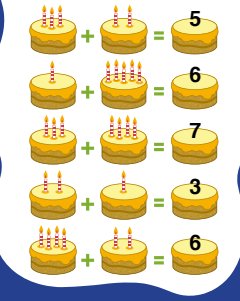


**19**

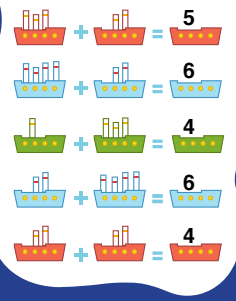


**20**

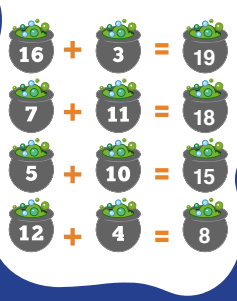

Find these books and more at:

**www.learnabee.club**

© 2021 Metis Learning Solutions Pvt. Ltd.

All Rights Reserved. Any reproduction of this content for commercial purposes will result in immediate legal action.

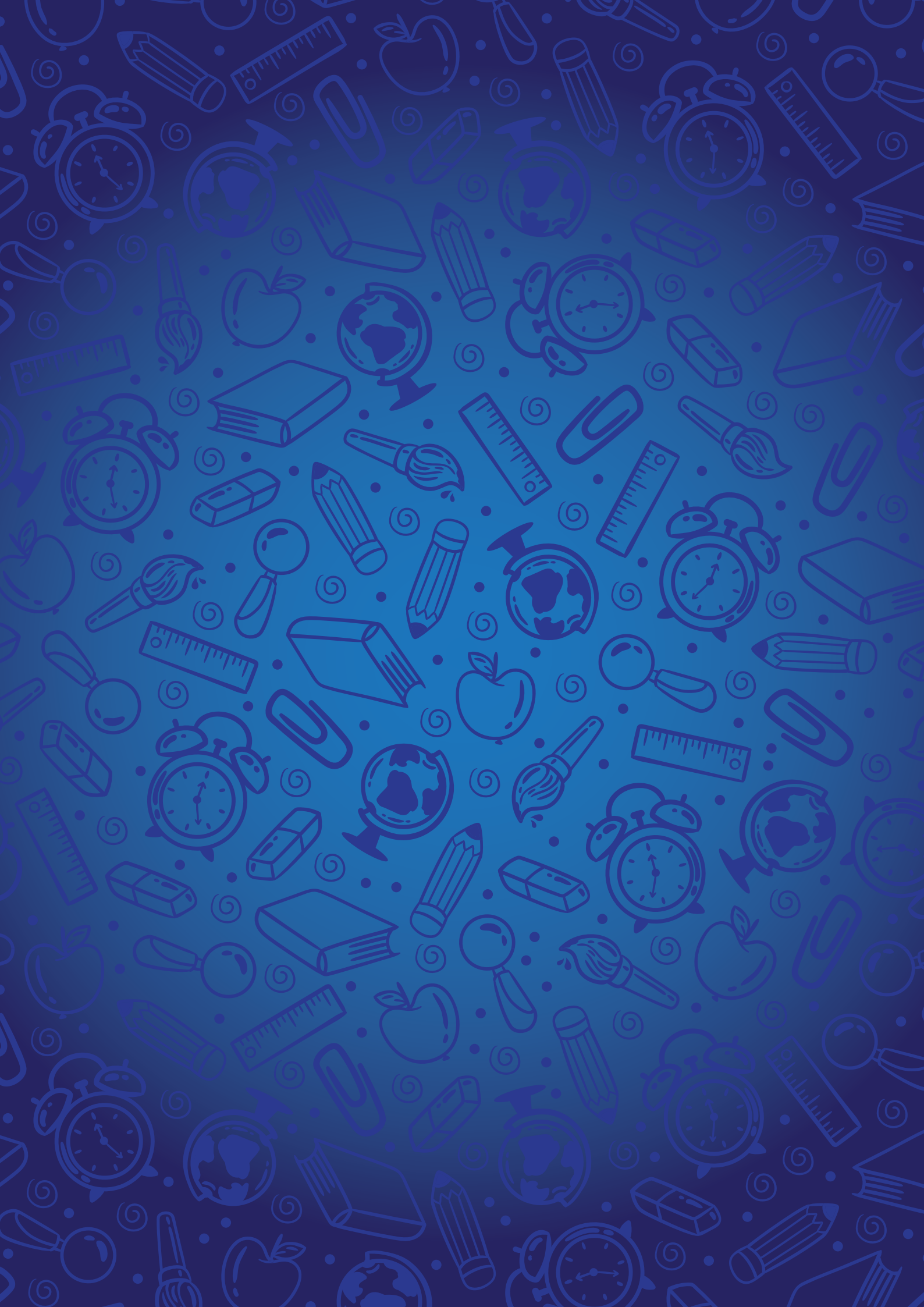